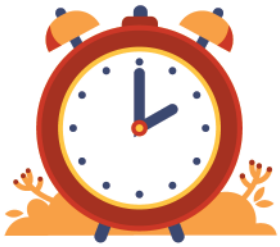

MEMBACA JAM

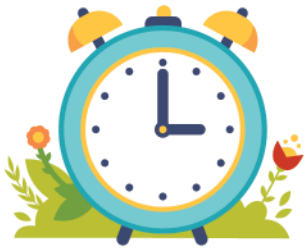

Gambarkan arah jarum jam yang sesuai dengan keterangan di bawah ini!

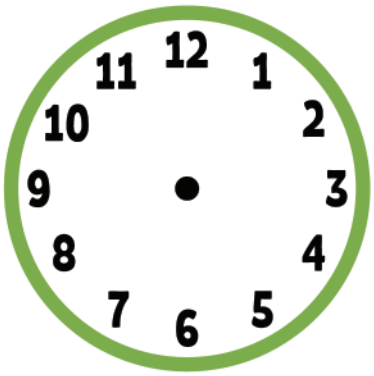

20.30

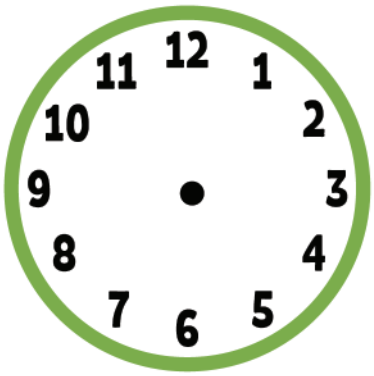

06.00

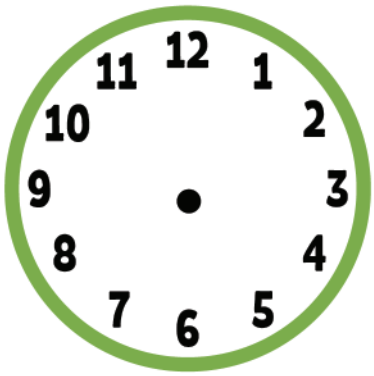

18.30

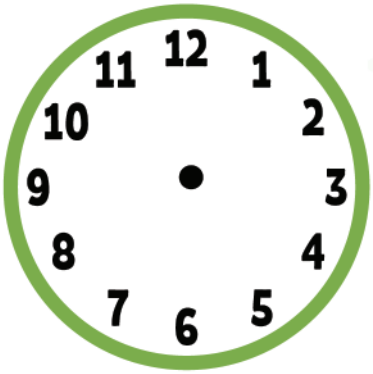

01.15

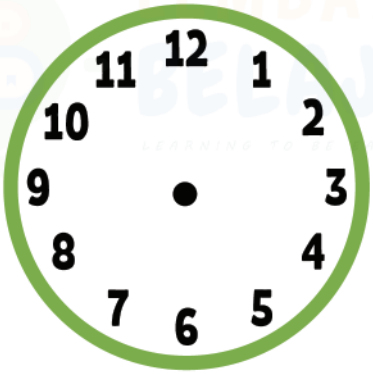

10.05

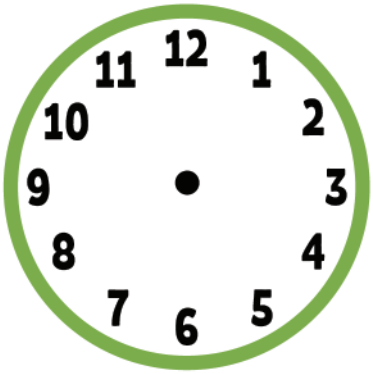

14.10

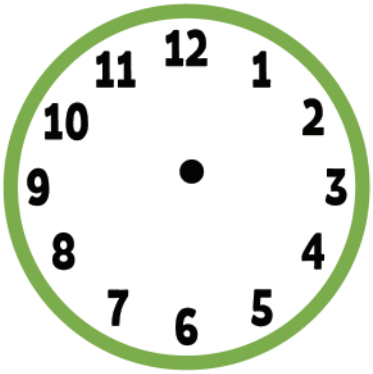

12.45

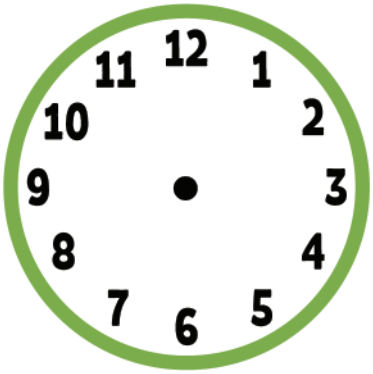

23.30

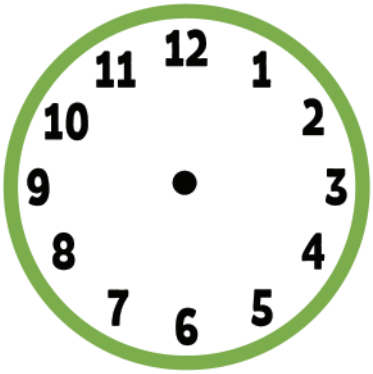

07.20

LEMBAR BELAJAR

Download gratis worksheet lainnya di LembarBelajar.com